***UNITED NATIONS SCHOOL* (I.E.D)**

THIRD TERM - WORKSHOP NATURAL SCIENCES - FIRST GRADE 2024

Teacher in charge:Marisol Yasno, Johanna Colmenares and Marillath Calderón

Name: _____ Date: 21 de Octubre de 2024

¡YOU KNOW THAT!

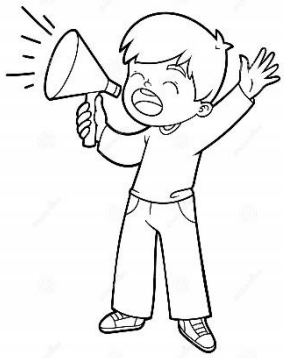

Materia es cualquier cosa que tenga peso y ocupe espacio. Todo lo que se puede ver y tocar está hecho de materia. La materia existe en tres formas principales: sólidos, líquidos y gases.

1.

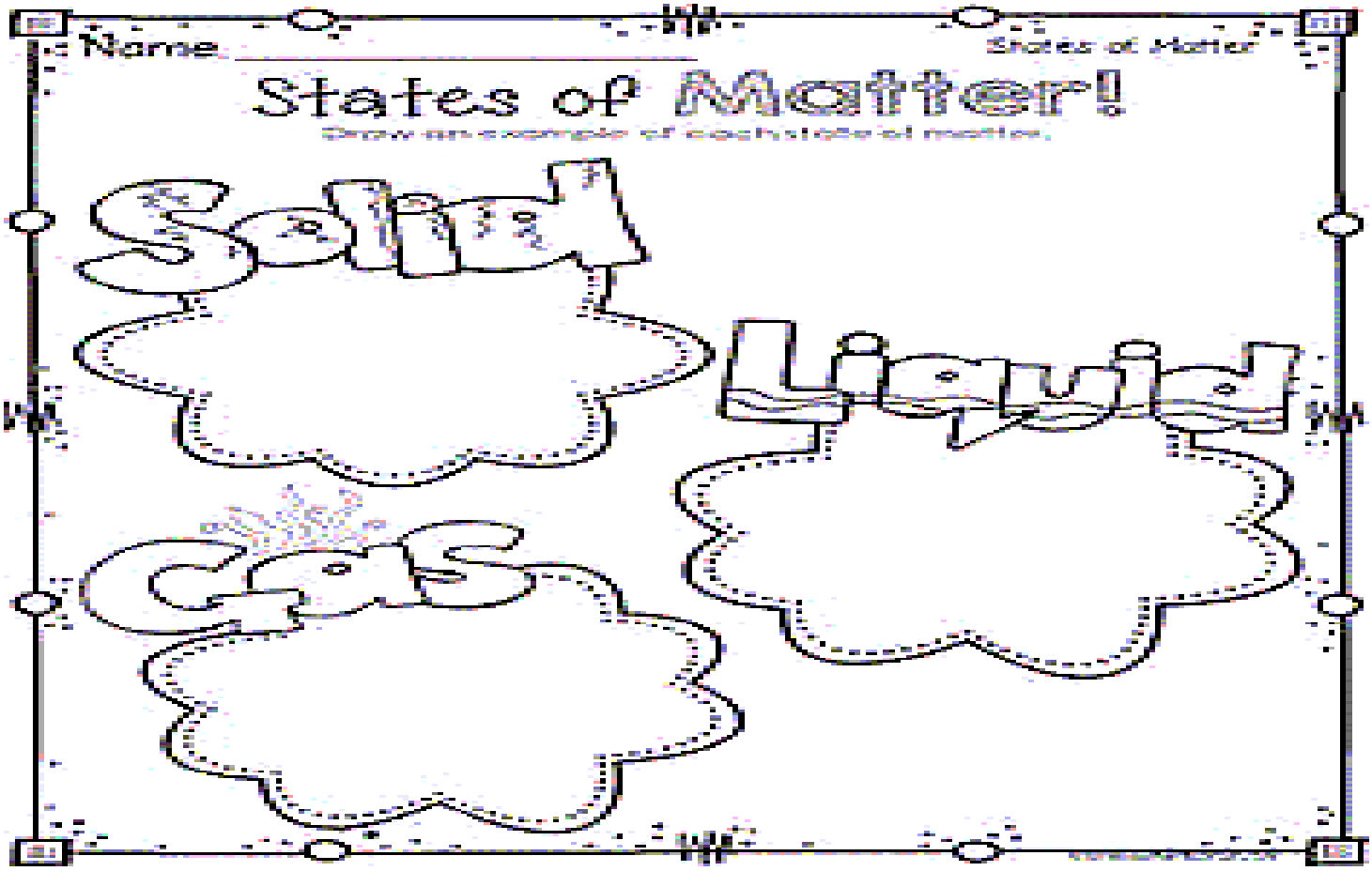

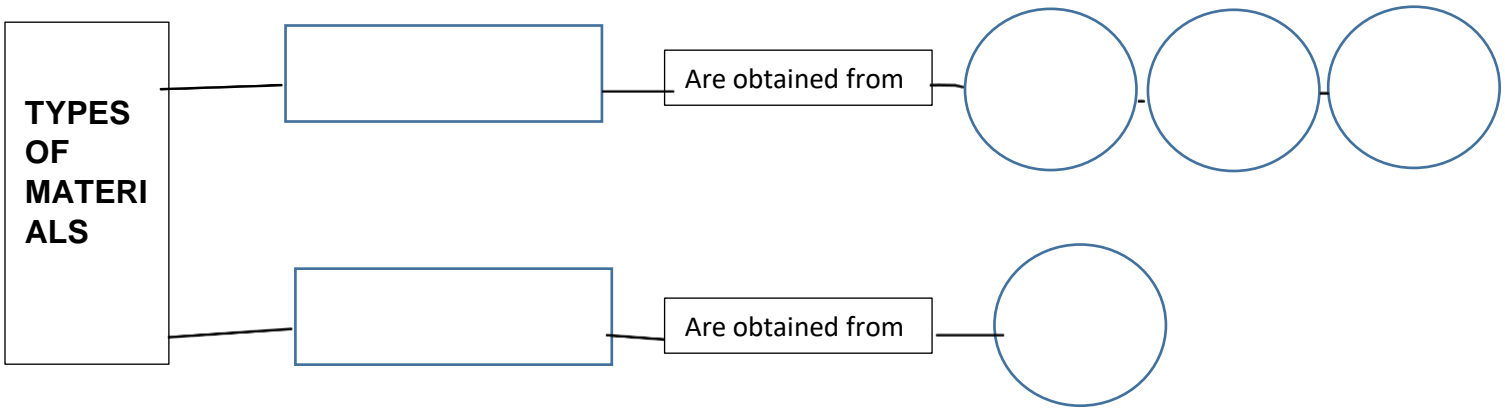

Draw 2 examples of each.

What is it made of?

PLASTIC METAL FABRIC WOOD

-Write what are they made of and colour the school subjects.

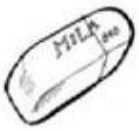

The rubber is made of_____

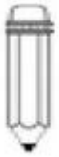

The pencil is made of_____

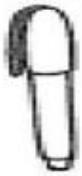

The pen is made of _____

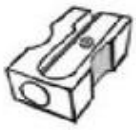

The pencil sharpener is made of_____

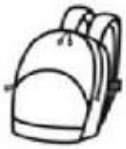

The bag is made of _____

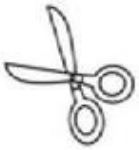

The scissors are made of _____

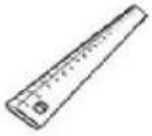

The ruler is made of_____

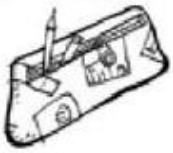

The pencil box is made of_____

I.Complete the sentence.

dress coins balloons table
mirror newspaper bottle wheels

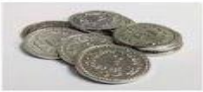

These _____ are made of _____.

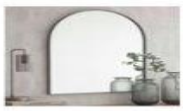

This _____ is made of _____.

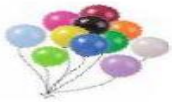

These _____ are made of _____.

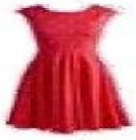

This _____ is made of _____ .

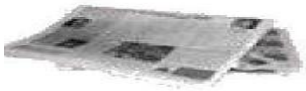

This _____ is made of _____.

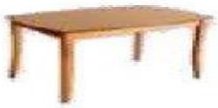

This _____ is made of _____ .

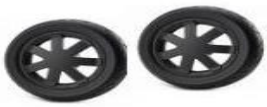

These _____ are made of _____.

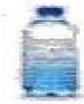

This _____ is made of _____ .

Join with a line the material with the property that most characterizes it

glass
Plastic
Fabric
eraser
metal

Flexible
Transparent
Resistant
Waterproof
Permeable

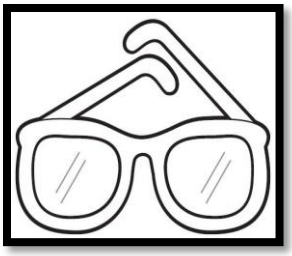

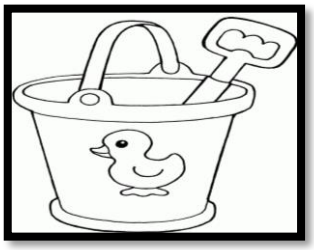

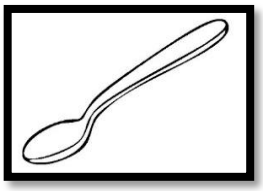

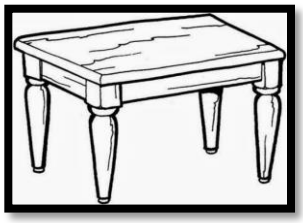

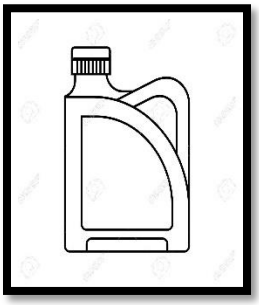

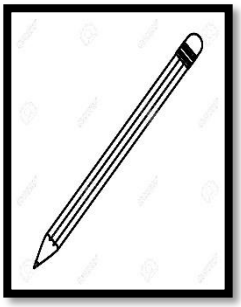

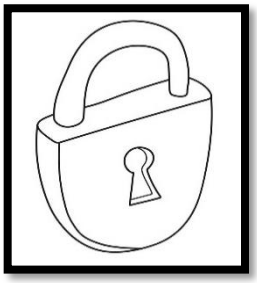

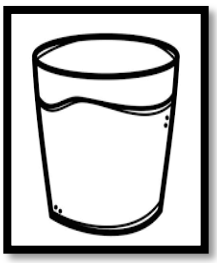

Cut, order and paste the images in the correct column.

Plastic	Wood	metal	glass